Counting Shapes

Name:

Count the number of shapes shown.

1) 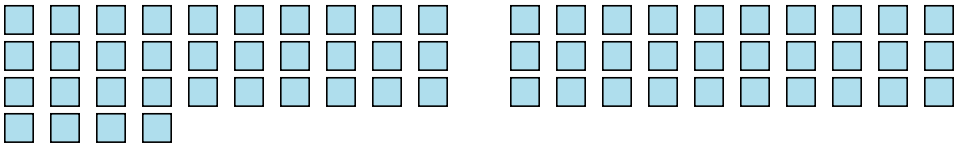

2) 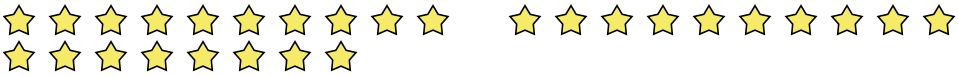

3) 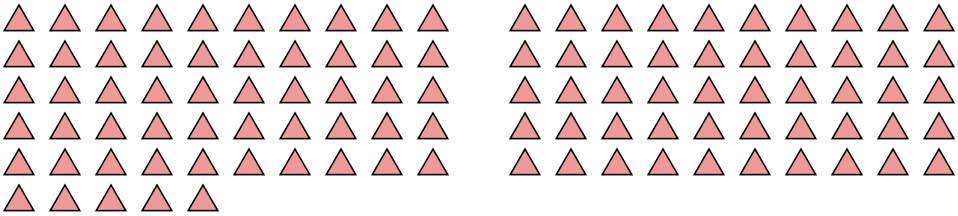

4) 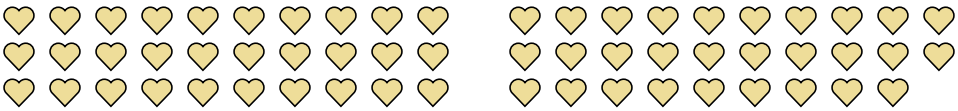

5) 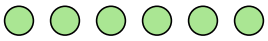

Answers

1. _____

2. _____

3. _____

4. _____

5. _____

1-5	80	60	40	20	0

Counting Shapes

Name: **Answer Key**

Count the number of shapes shown.

1)

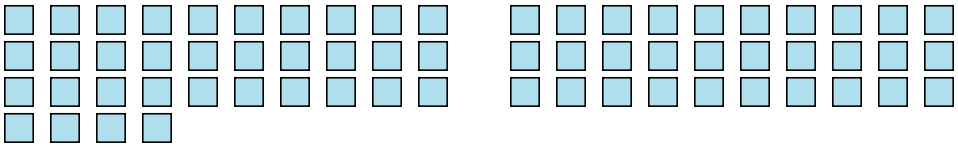

2)

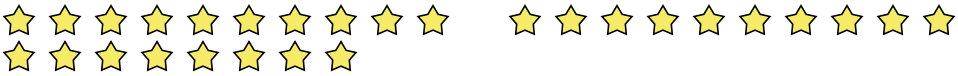

3)

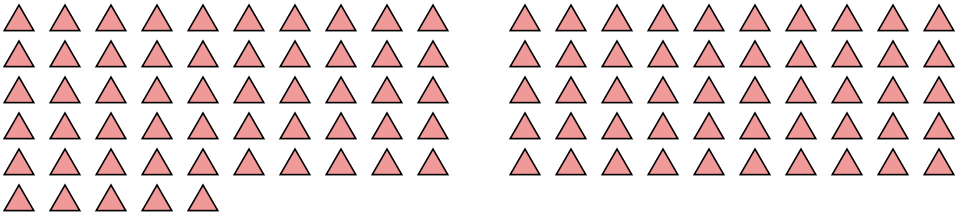

4)

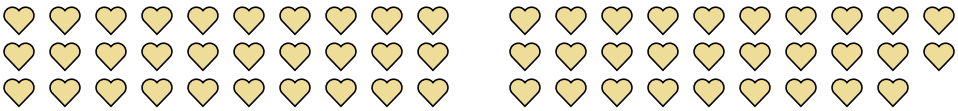

5)

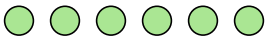

Answers

1. **64**
2. **28**
3. **105**
4. **59**
5. **6**

1-5	80	60	40	20	0